Date_____ Name_____

Shivalik Public School
CLASS - 2
Maths Worksheet -2
Measurement

Q1. Write the units of measurement.

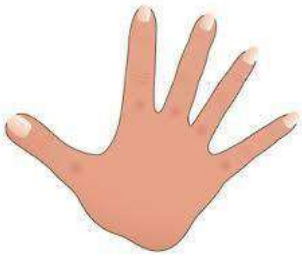

_____

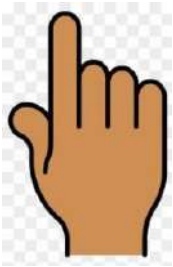

_____

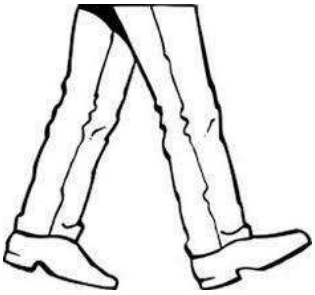

_____

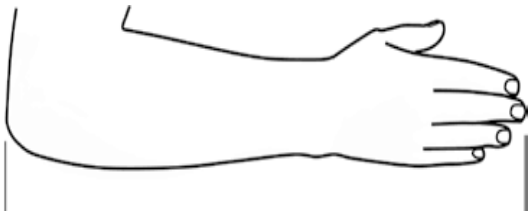

_____

Q.2 Fill in the blanks.

1. _____ is the standard unit of length. (metre / pace)
2. _____ is the non – standard unit of length. (cubit /metre)
3. How many glasses of water can fill half of a bucket _____ (two / eight)
4. A book is _____ than a table . (lighter / heavier)
5. An / A _____ lighter than a dog. (rat / elephant)
6. A bag is _____ than a pencil box . (lighter / heavier)

Q3.

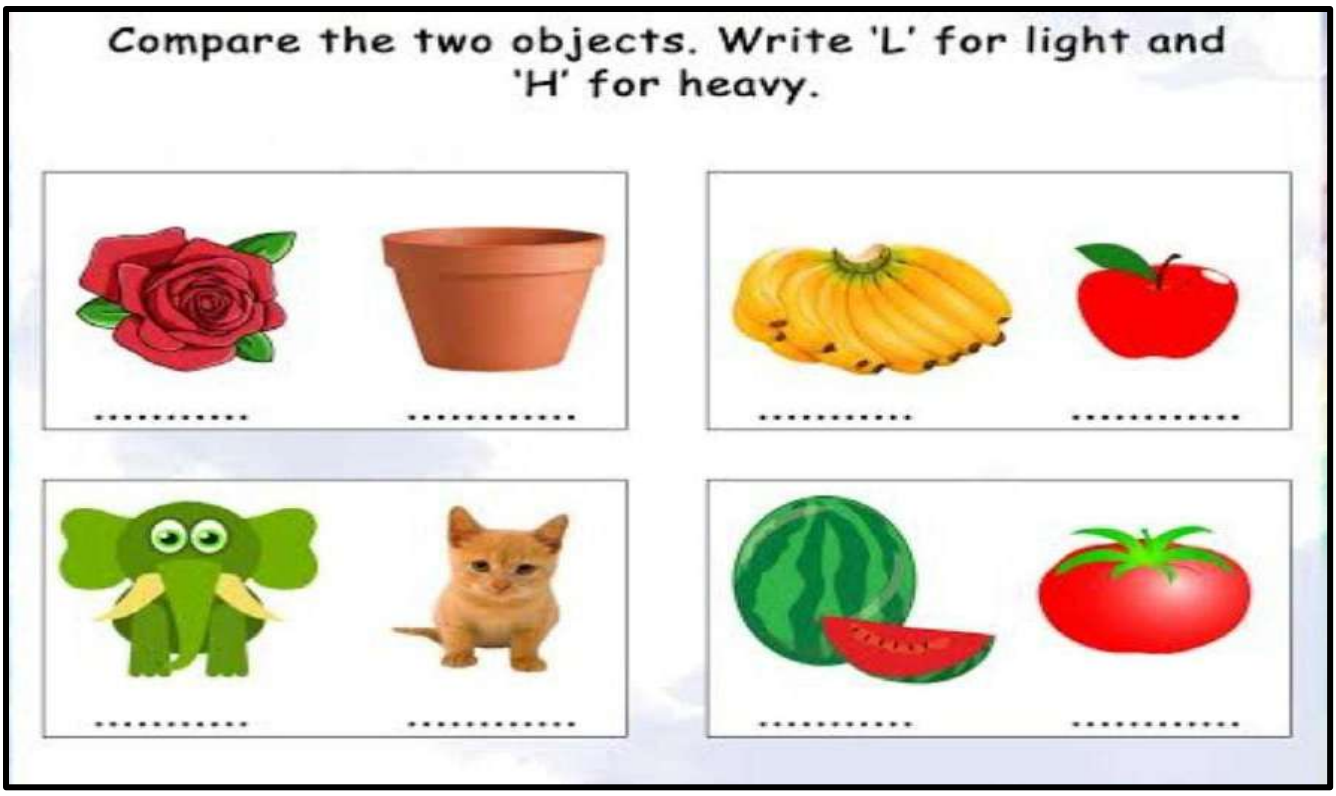

Q4.

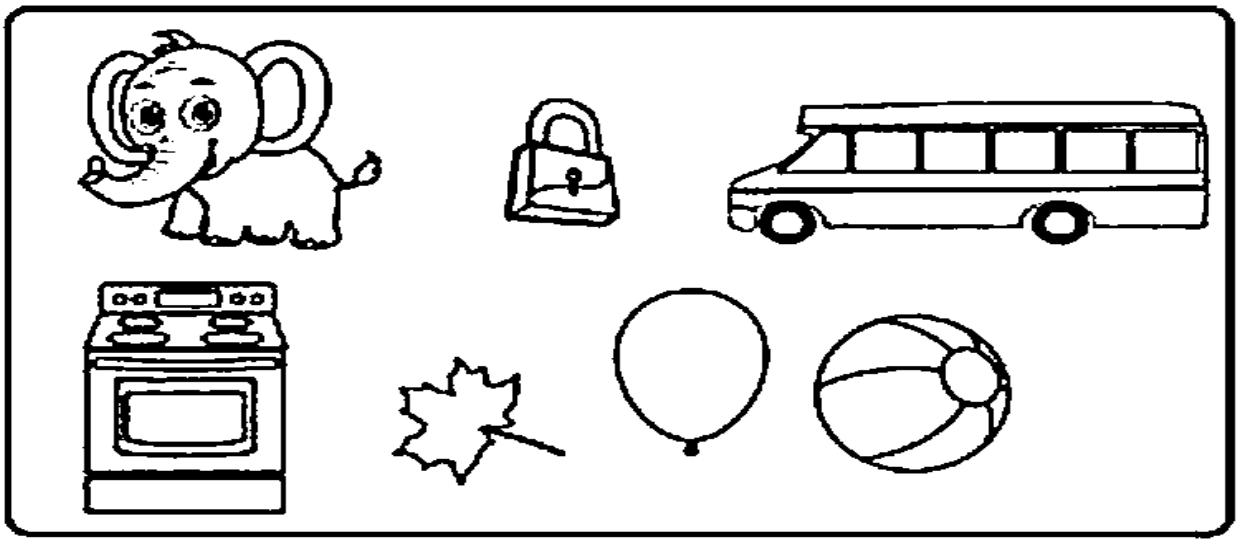

Colour the objects which are heavy -:

Q5.

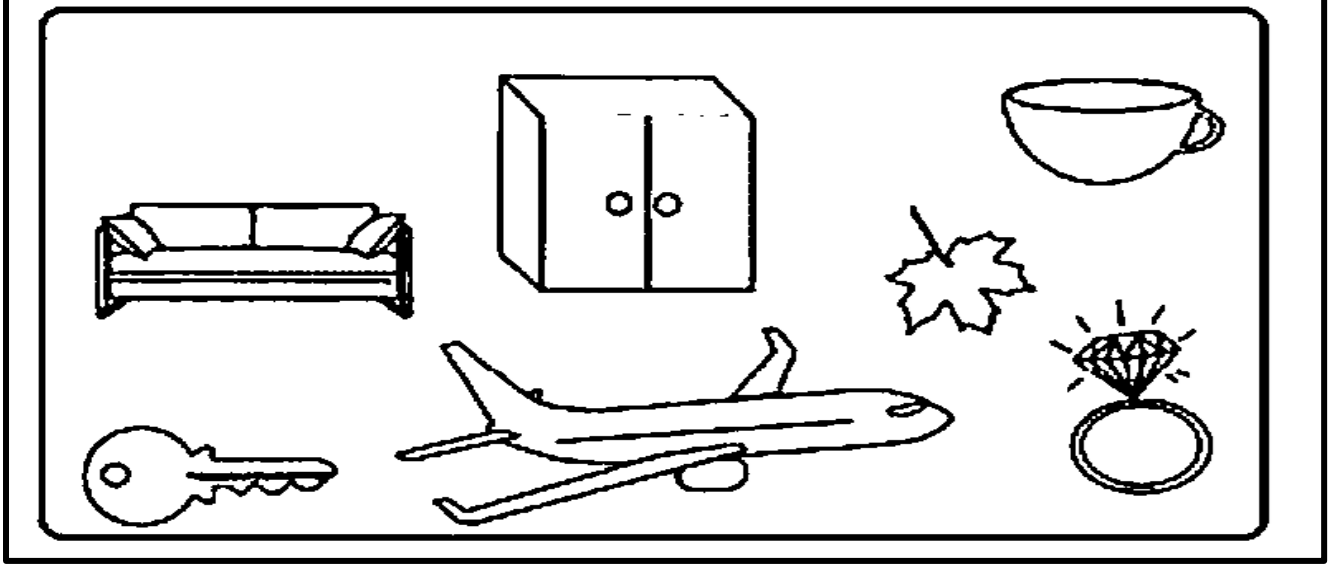

Color the objects which are light.

Q6. Circle the object that can hold <u>most</u> and Cross the object that can hold <u>least</u> amount of liquid -:

1.

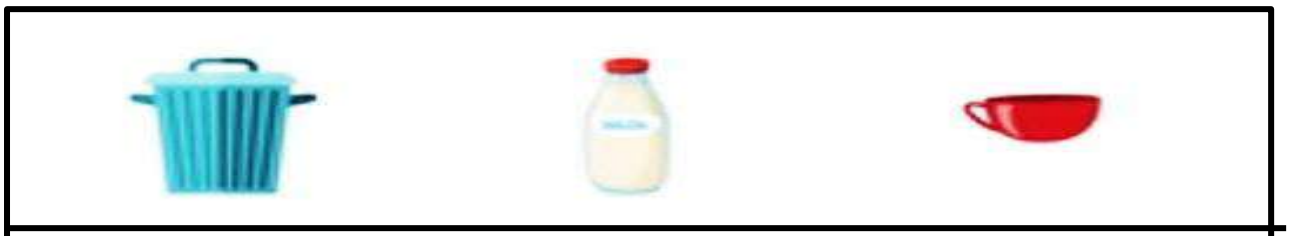

2.

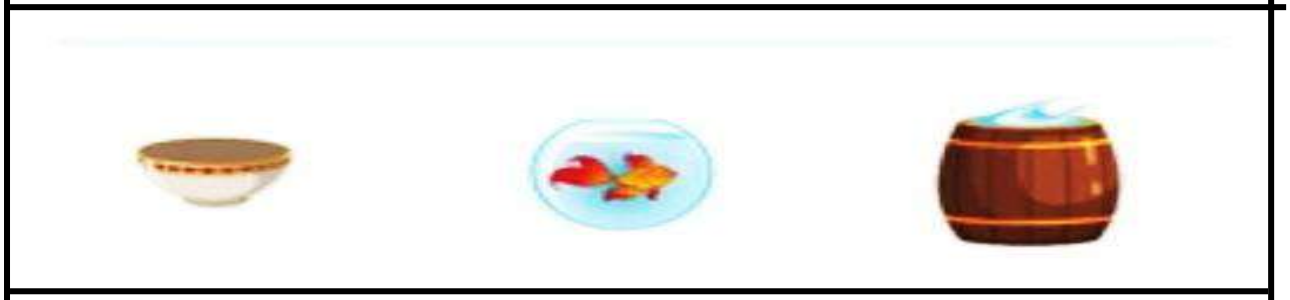

3.

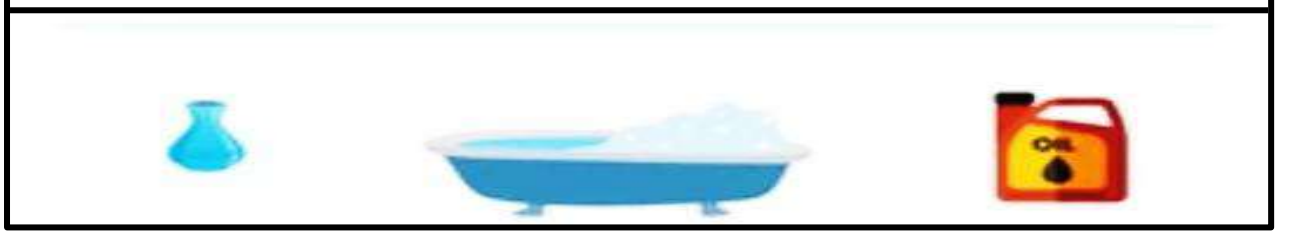

Q7. Answer the following -:

1.

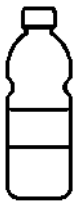

How many glasses can fill a bottle ? _____

2.

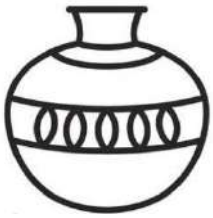

How many bottles can fill a matka ? _____

3.

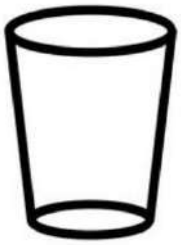

How many cups can fill a glass ? _____

4. Find out the places where you can check your weight - :

1. _____ **2.** _____ **3.** _____

Q8.

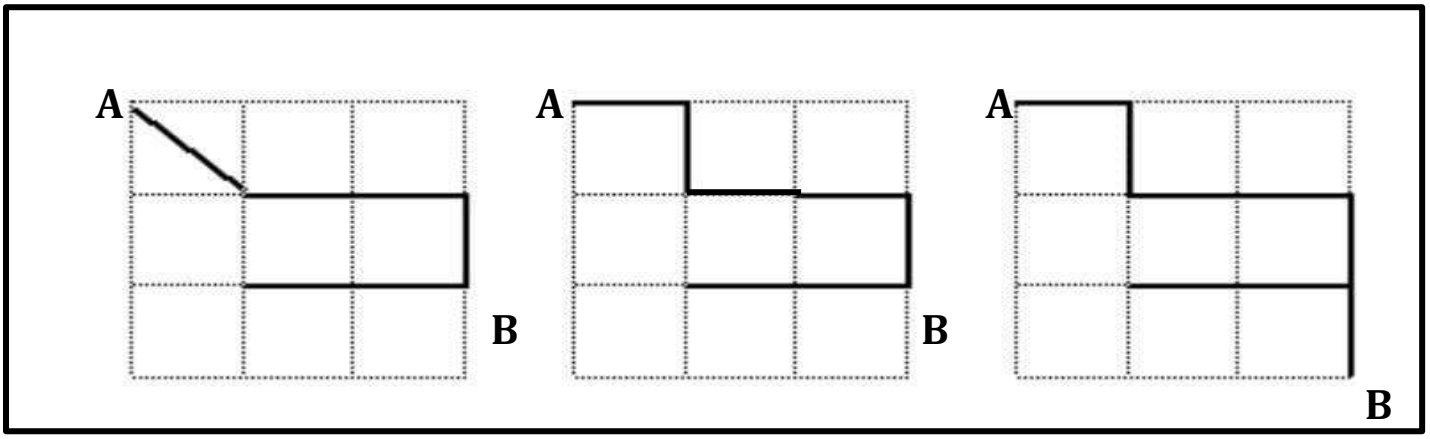

Tick (✓) the longest path from A to B -:

Q9. Table of 7

SHIVALIK PUBLIC SCHOOL

MATHS WORKSHEET (CLASS – II)

Q1. Answer the following questions:

a

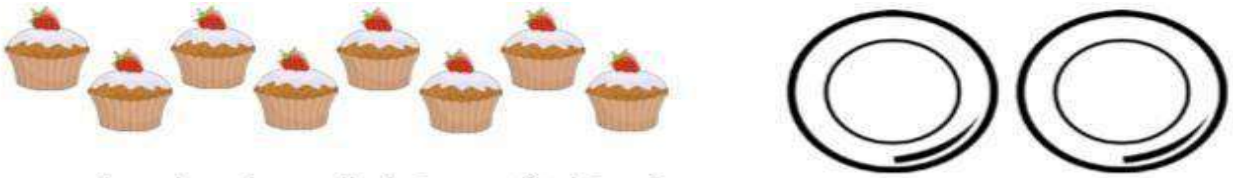

_____ cupcakes shared equally between 2 plates is _____.

b

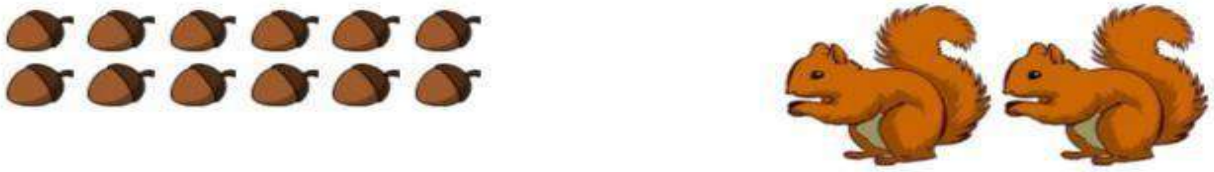

_____ acorns shared equally between 2 squirrels is _____.

c

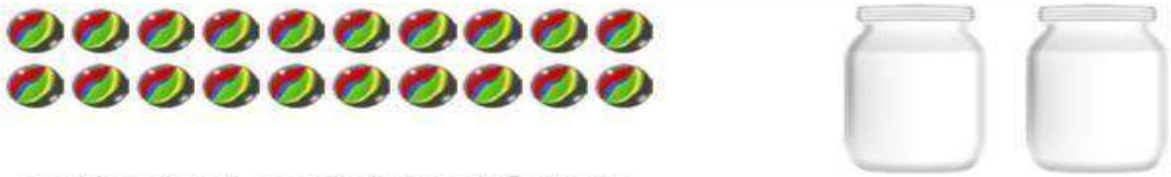

_____ marbles shared equally between 2 jars is _____.

Q2.

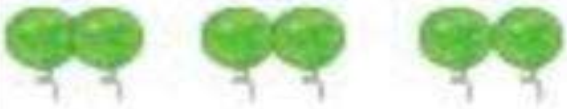

Solve by repeated addition :

____ + ____ + ____ = ____

____ x ____ = ____

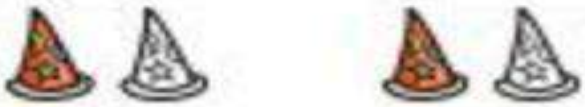

____ + ____ = ____

____ x ____ = ____

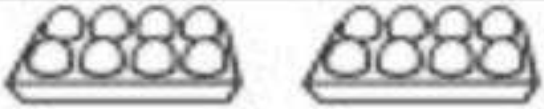

____ + ____ = ____

____ x ____ = ____

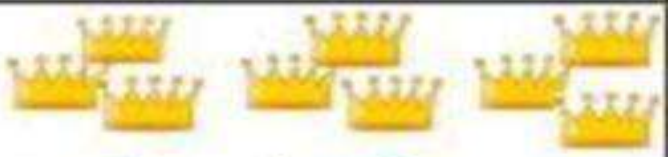

____ + ____ + ____ = ____

____ x ____ = ____

Q3. Complete the following Months of the year.

_____, February , , _____, May, June , ____, August, _____, _____ November , _____.

Q4.

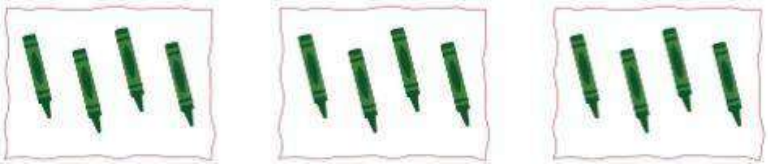

Answer the questions:

a) There are _____groups.
b) Each group has _____crayons.
c) Total crayons = _____.

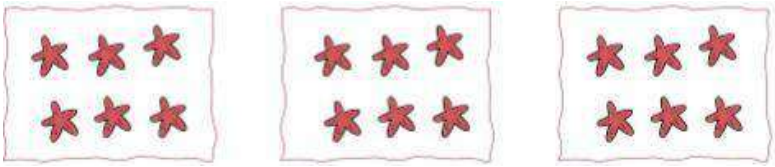

a) There are _____groups.
b) Each group has _____stars.
c) Total stars = _____.

Q5. Write the correct time .

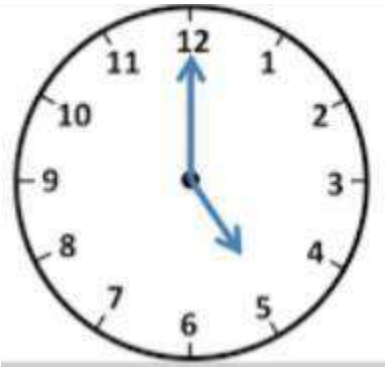

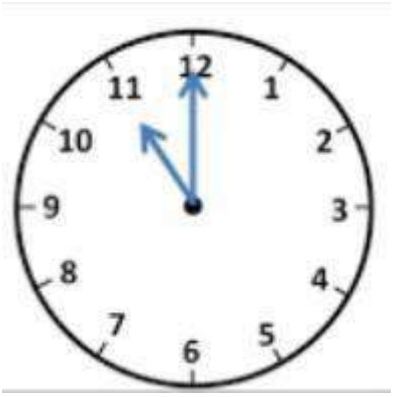

a) _____ **c)** _____

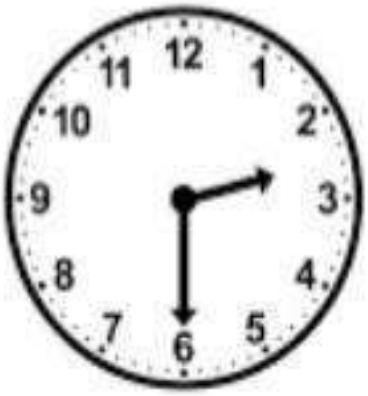

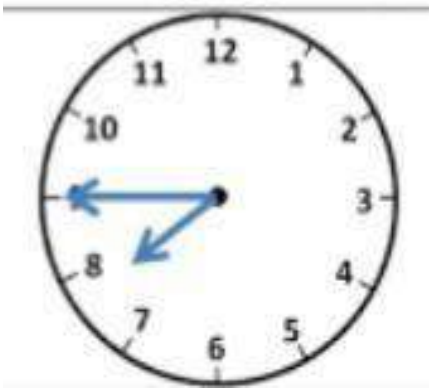

b) _____ **d)** _____

SHIVALIK PUBLIC SCHOOL
CLASS -2
MATHS WORKSHEET
TERM-2
DATA HANDLING

Q1.

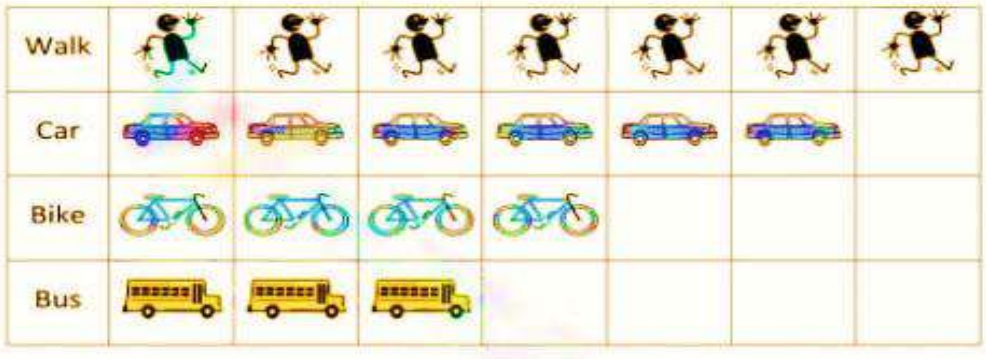

This is how children come to school on Monday . Each symbol shows how one child go to school .

1. How many children walk to school ? _____

2. Number of children like to go by bike? _____

3. How many children come by car ? _____

4. The number of children who like to go by bus _____

(more than / less than / equal to) the number of children who like to walk

Q2.

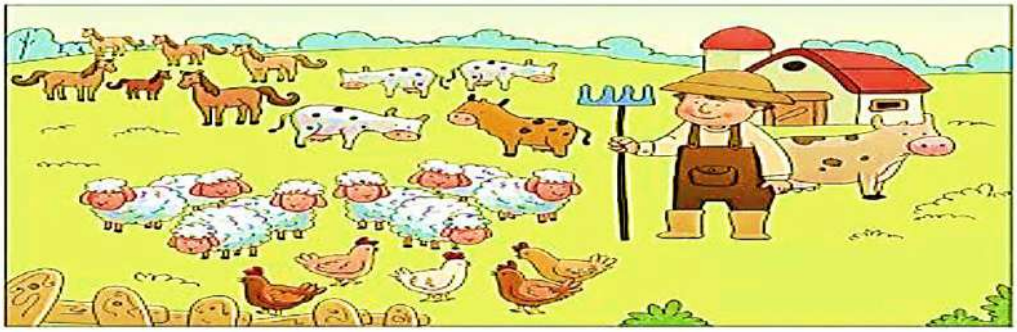

Discuss the given picture and fill the table-:

Name	Number
Hens	
Cows	
Horses	
Sheep	

Q3.Use the above table to draw faces ☺ to show the number of animals In the chart below. (☺ = 1 animal)

NUMBER OF STUDENTS	SMILES
HENS	
COWS	
HORSES	
SHEEP	

Look at the chart and fill in the blanks -:

1. How many number of cows are there ?_____

2. Which animal is maximum in number ? _____

3. Which animal is least in number ? _____

4. How much more horses are there than the cow ? _____

5. Write the total number of animals in the farm ? _____

SHIVALIK PUBLIC SCHOOL, MOHALI

CLASS 2

MATHS WORKSHEET

TOPIC: Fun at the Fair

Q1.

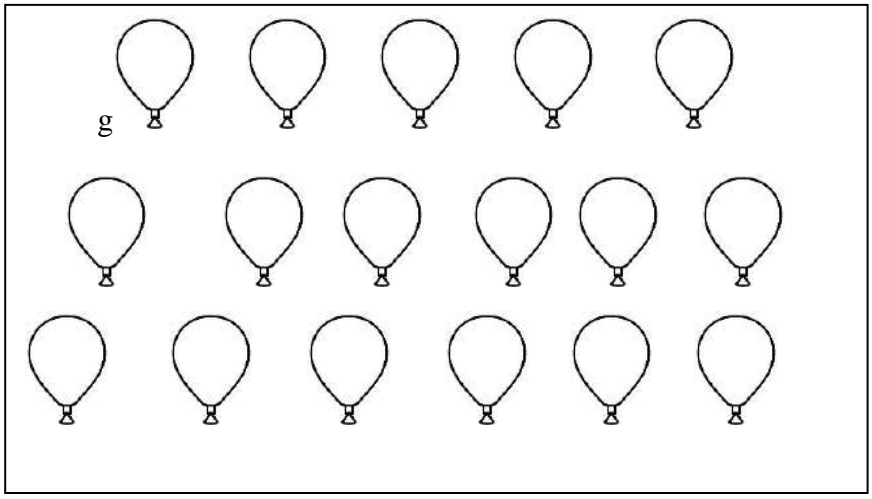

Rohan comes across a Pop the balloon game He will get 3 chance for ₹ 10

Prize Money

Pink balloon ₹ 2

Red balloon ₹5

Green balloon ₹ 10

Yellow balloon ₹ 20

Blue balloon ₹30

Orange balloon ₹1

A. Draw and colour the balloons.which he has to pop if he wants to get the following amount.

	₹23
	₹15
	₹32

B. If Rohan had four chance, by popping which differently coloured balloons ca he make the most money? Draw and colour them.

Q2. The following statement describe the notes and coins combination. State whether it is true or false.

a

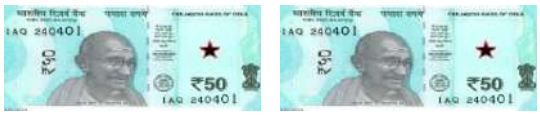

is same as two 50 -rupee notes

b.

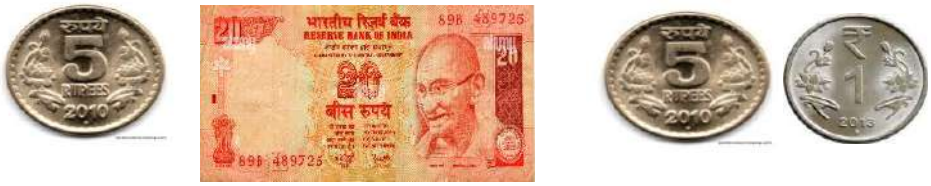

is same as one 20 -rupee note and three 5-rupee coin

C.

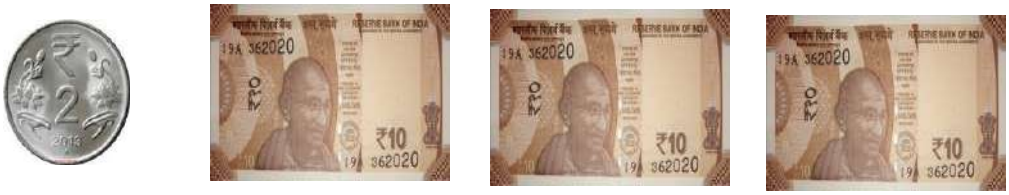

is same as 32 rupees

Q3.Make different combination to make the given amount

Amount	₹ 1	₹2	₹5	₹10	₹20	₹30
₹35						

Q4.Let's buy.

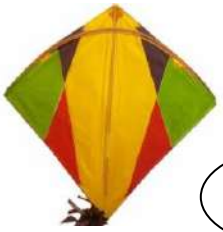

RS.7

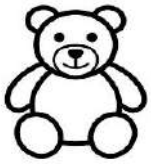

RS.30

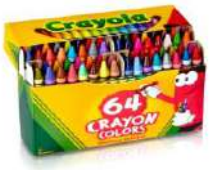

RS.15

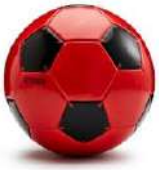

RS.25

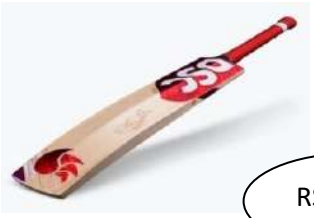

RS.20

Fill in the blanks

a) Meena can buy 2kites and 1 bat for ₹_____

b) Neha can buy 1 ball and 2 teddy for ₹ _____

c) Karan can buy crayons and bat for ₹ _____

Q5.Answer the following

a.How many 20 paise will make ₹1? ☐

b. How many 25 paise will make ₹1? ☐

c. How many 50paise will make ₹ 1? ☐

Shivalik Public School

Class-2

Lesson-Decoration for Festivals

Worksheet-Addition & Subtraction (1)

Q1.

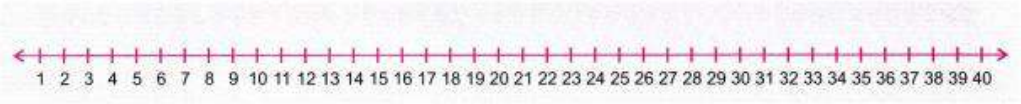

Addition on number line

(c) 25 + 15 = _____

(d)

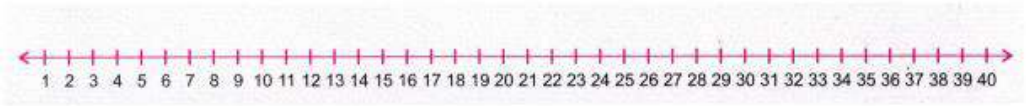

27 + 12 = _____

Q2.

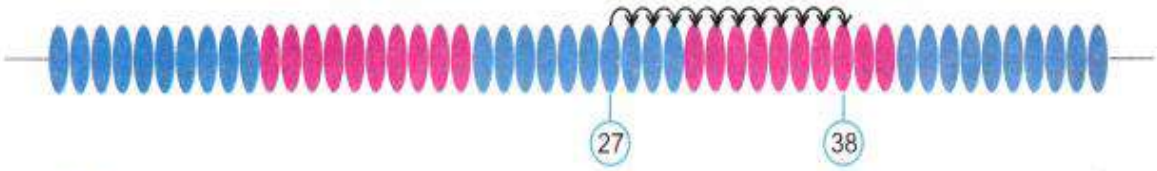

Let us do it on Ginladi

(a) 27 + 11 = 38

(b)

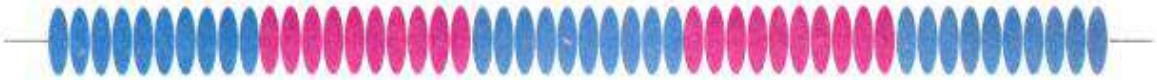

36 + 11 = _____

(c)

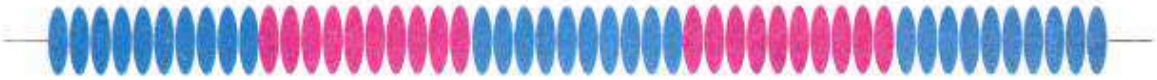

34 + 13 = _____

Q3.

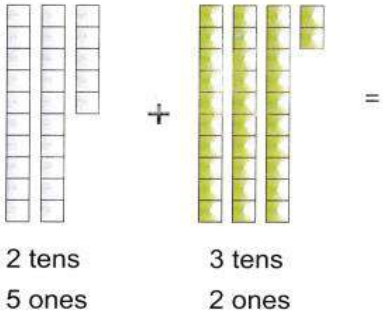

Let us find the total number of blocks.

Q4.

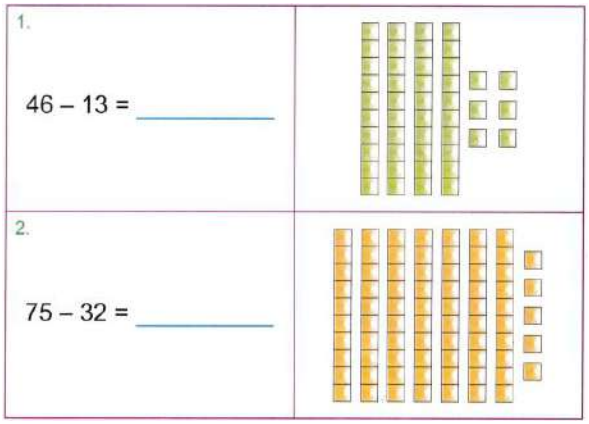

Let us Subtract .

Q5. Add these Numbers.

+

T	O
3	5
5	3

+

T	O
4	0
2	9

+

T	O
6	5
2	8

+

Q6. Subtraction

.

	T	O
−	4	7
	2	3

	T	O
−	5	0
	3	6

	T	O
−	6	1
	2	7

Q7. Word Problem.

a. One basket of apples contains 42 apples and the other basket contains 21 apples. So how many apples are their in total?

T	O

Ans:- _____

_____

_____

Ans:- _____ apples.

b. There are 33 students in a class.15 are girl students. How many are boy students in the class?

T	O

Ans:- _____

_____

_____

Ans:- _____ boy students.

Q8.

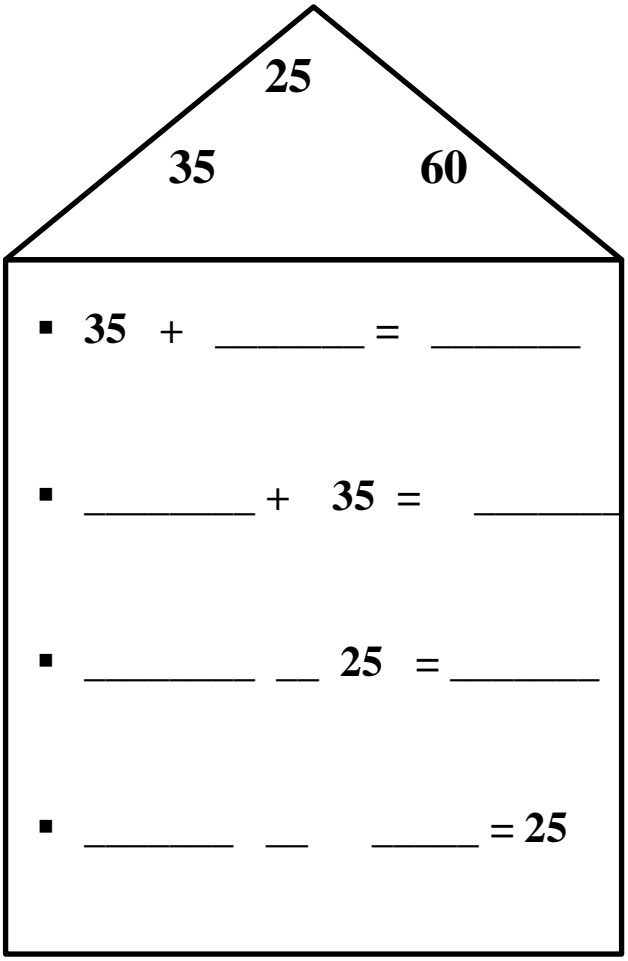

Fill the missing numbers to complete the addition and subtractio fact.

Dodging Tables

4	**X**	**3**	=	
5	**X**	**6**	=	
2	**X**	**8**	=	
1	**X**	**0**	=	
3	**X**	**9**	=	
6	**X**	**7**	=	
7	**X**	**3**	=	
4	**X**	**9**	=	

Shivalik Public School

Class-2

Lesson-Which Season is it?

Worksheet-Time and Direction

Q1. See the given clock and tick the correct time.

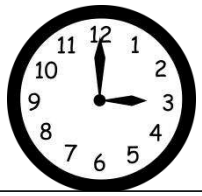

comes back from school _ 3:00 p.m 3:00 a.m

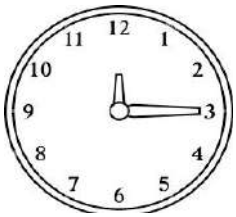

takes lunch at _ 12:10 p.m 15 minute past twelve p.m

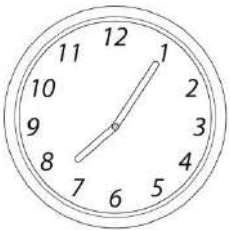

have breakfast at _ 8:05 a.m 1:40 p.m

Q2. Draw hour hand and minute hand on the clock.

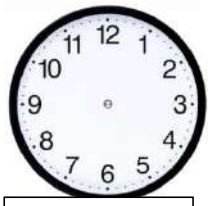

1:00 pm

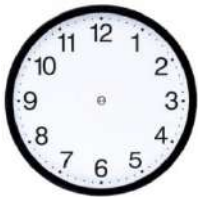

9:15 p.m

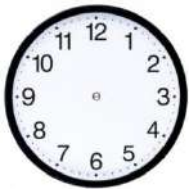

20 minute past 6

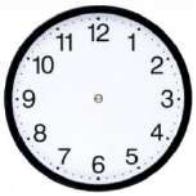

11:40 a.m

Q3. How long does it takes ? Fill in the blanks with **days, hours ,months,minutes**

- brushing teeth- _____
- knitting a sweater by grandmother- _____
- change of season- _____
- spending time in school everyday- _____

Q4.Match the season with festival.

A. Spring	Republic day
B. Summer	Holi
C. Monsoon	Dussehra
D. Autumn	Guru Purnima
E. Winter	Independence day

Q5.

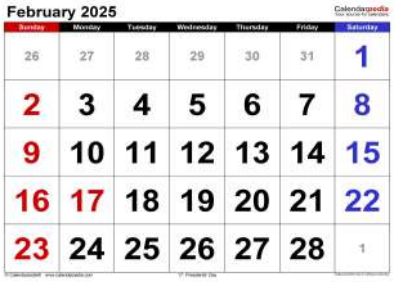

Looking at the calendar given, answer the following questions.

- How many total days are there in the month?

Ans:- _____

- Is 2025 is a leap year ? Write yes or no.

_____

- What is the date for second Saturday of the month of February?

_____

Q6. If you are facing the Sun in the morning,

- Your right hand shows _____ direction.
- Your left hand shows _____ direction.
- Your back will show _____ direction.

Q7. Fill in the Blanks.

- There are _____ days in leap year.
- _____ is the shortest month of the year.
- _____ device used to show direction.
- There are _____ days in a week.